Telling the Time in Blocks of 5 Minutes

Professor Pike Lafayette Braddock Esquire has a new pocket watch, but he needs help to know what time it is.

1. 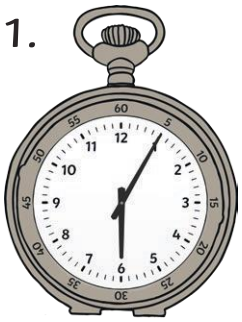

2. 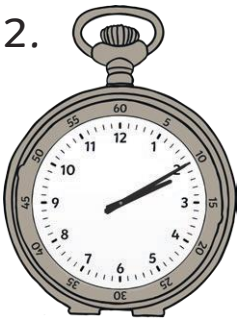

3. 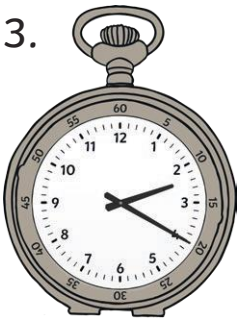

4. 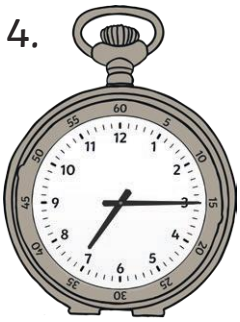

5. 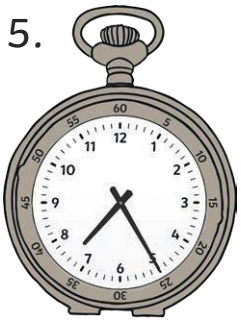

_____ _____ _____ _____ _____

6. 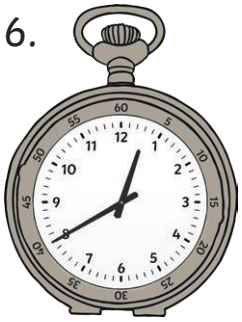

7. 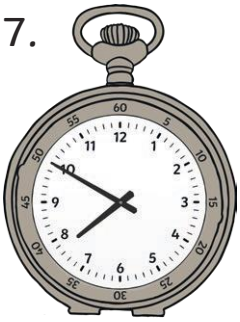

8. 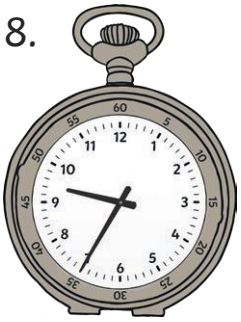

9. 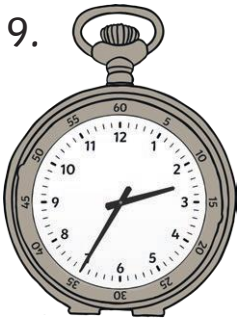

10. 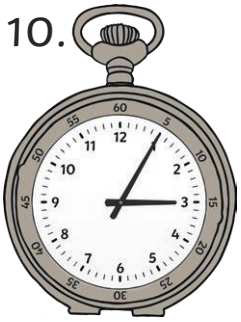

_____ _____ _____ _____ _____

The hands of the professor's pocket watch have fallen off! Draw them on so he knows what time it is.

11. 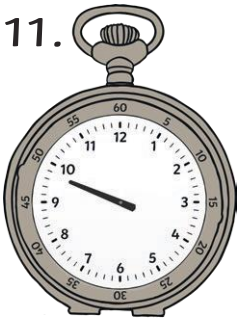

5 minutes to 10

12. 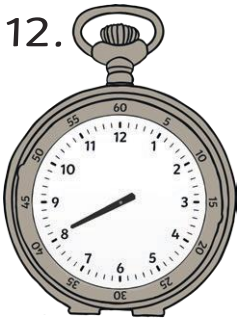

10 minutes past 8

13. 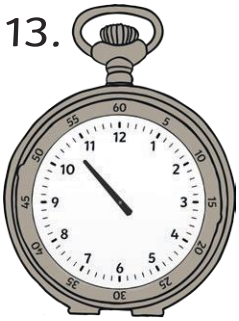

20 minutes to 11

14. 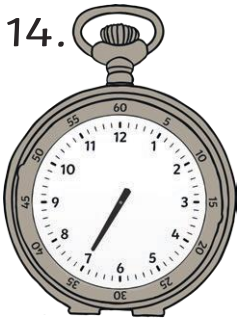

5 minutes past 7

15. 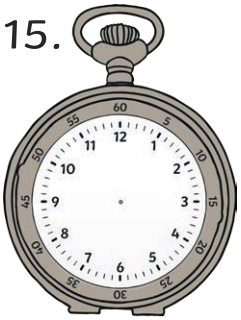

25 minutes past 4

16. 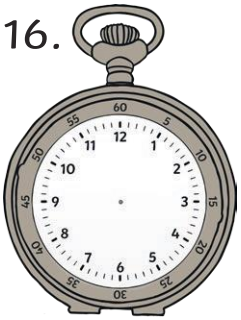

25 minutes to 9

17. 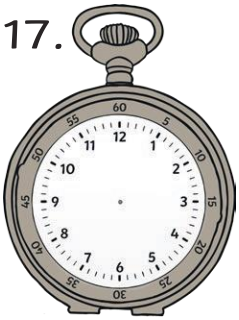

15 minutes (quarter to) to 1

18. 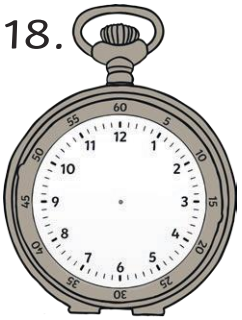

15 minutes past (quarter past) 9

Telling the Time in Blocks of 5 Minutes
Answers