Name the 2D Shape

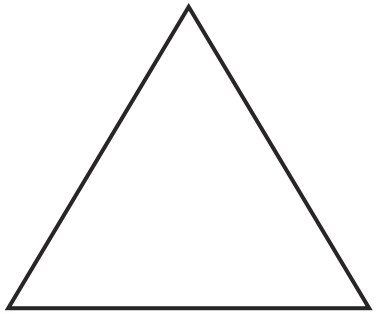

Number of sides _____

Name _____

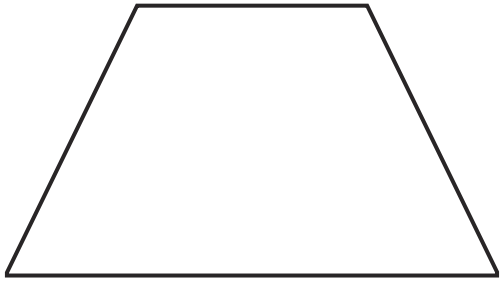

Number of sides _____

Name _____

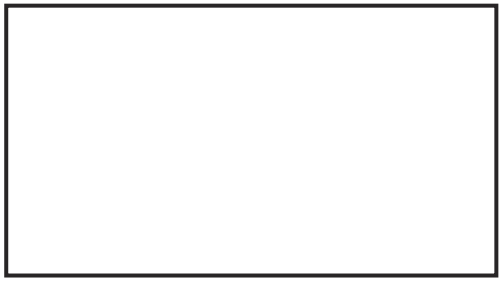

Number of sides _____

Name _____

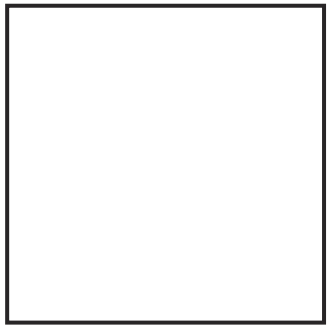

Number of sides _____

Name _____

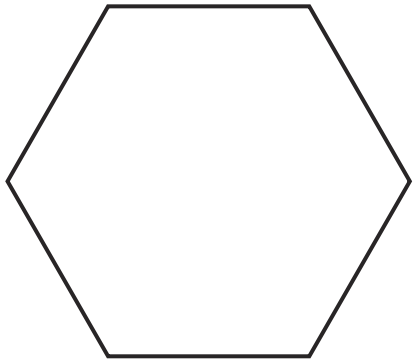

Number of sides _____

Name _____

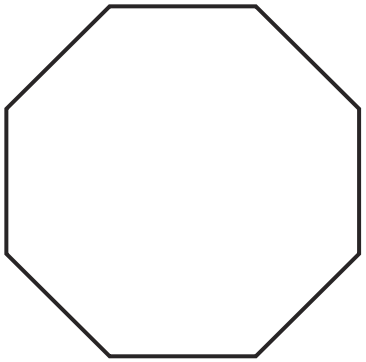

Number of sides _____

Name _____

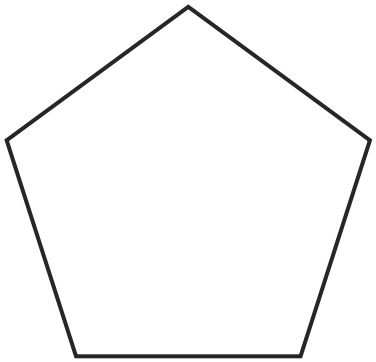

Number of sides _____

Name _____

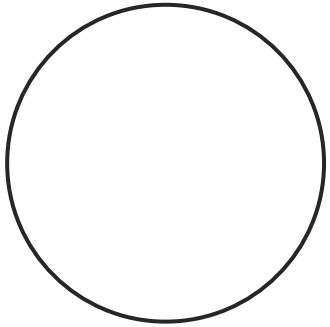

Number of sides _____

Name _____

visit twinkl.com

Name the 2D Shape

Challenge 1

Look around the room for objects of these shapes and write the name of the object in the box below.

Shape	Object	Object	Object
circle			
square			
triangle			
oblong			
quadrilateral			

Challenge 2

Can you draw these shapes and name them?

A shape with 3 straight sides. Name:	A shape with 6 sides. Name:	A shape with 4 sides. Name:

visit twinkl.com