# Maths 3

WALT – make an array to find an answer

Starter: Can you **make** an array using resources for…

# 5 x 2

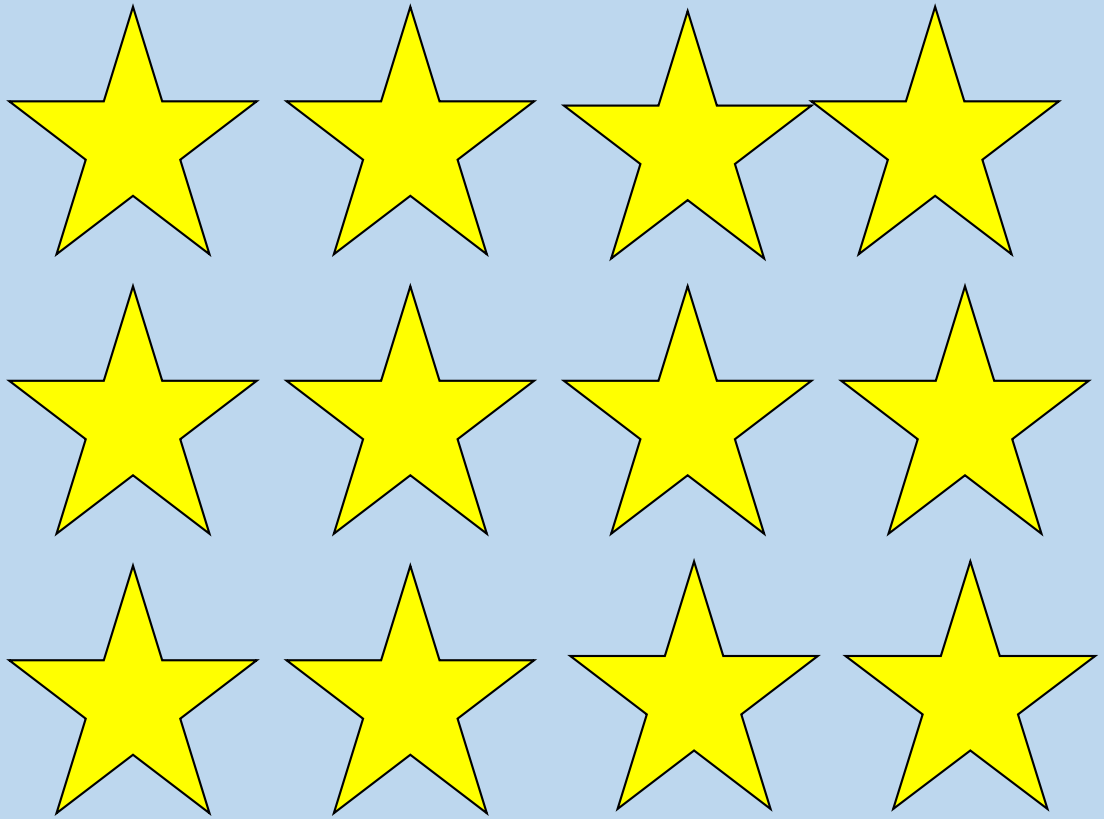

What does this array show?
Can you explain to someone how you know?

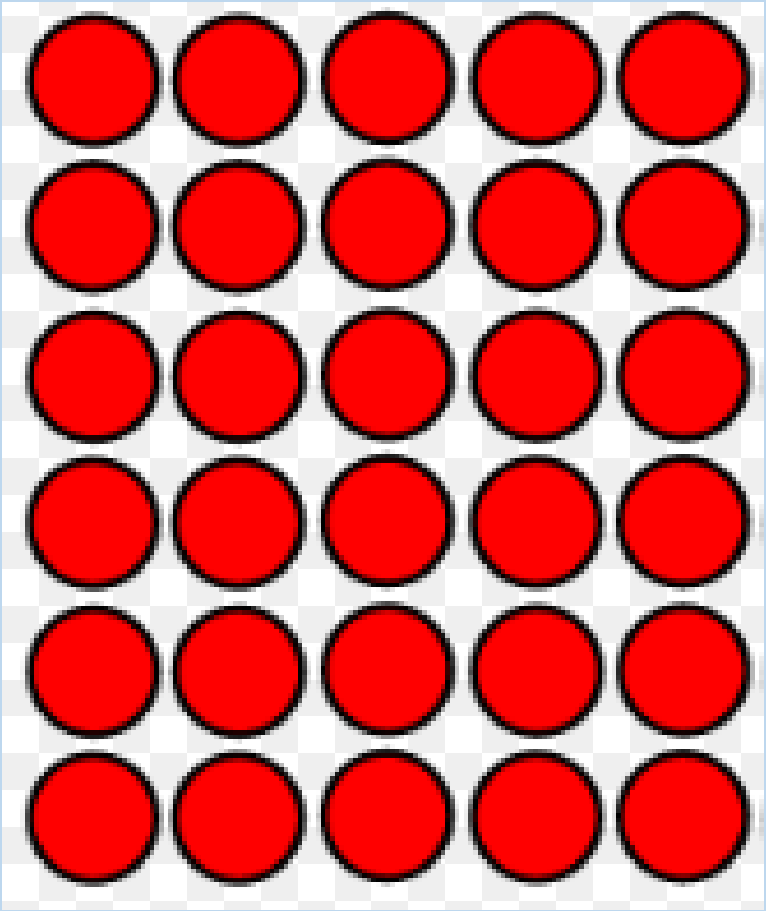

Using dots can you draw an array showing…

# 6 x 5

x 5

6

To help us we can count in 5s to work out the answer!

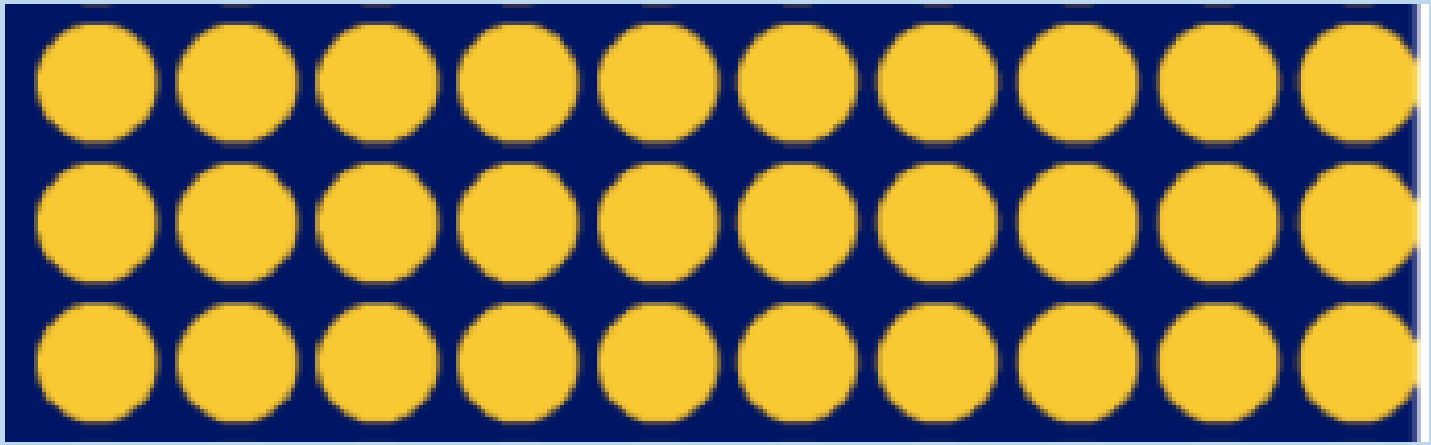

Using dots can you draw an array showing…

# 3 x 10

x

10

3

What could you count in to find the answer?

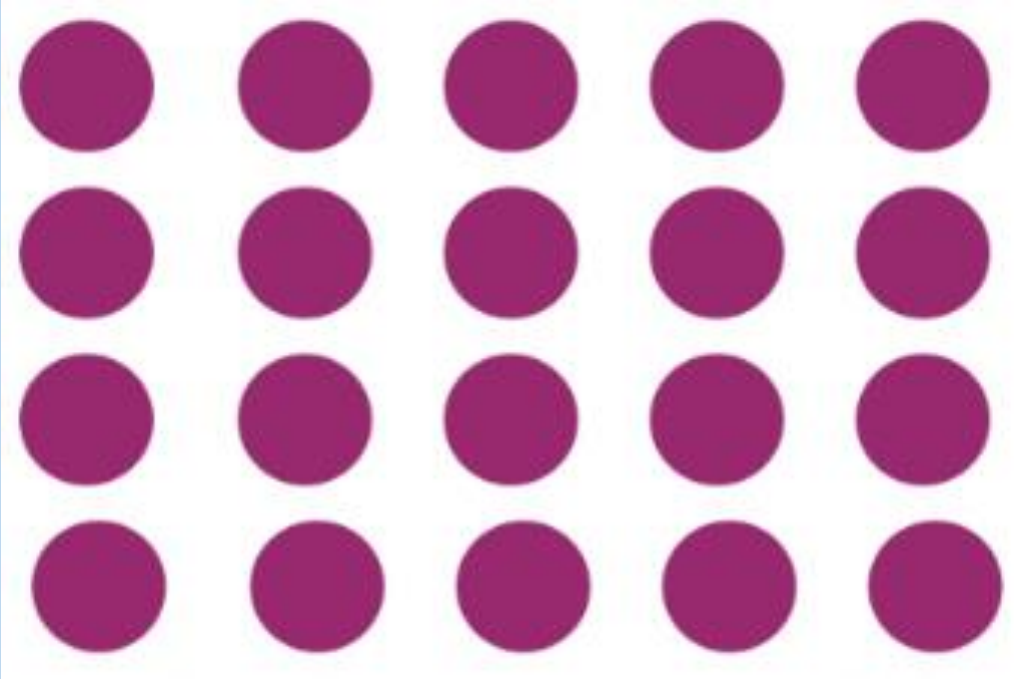

Using dots can you draw an array showing…

# 4 x 6

Is this correct?

Why not?
Can you correct it?

# Can you draw arrays and work out the answers to these questions?

| Spicy | Hot |
| --- | --- |
| 2 x 4 = | 6 x 4 = |
| 3 x 5 = | 3 x 7 = |
| 4 x 10 = | 10 x 5 = |
| 5 x 6 = | 8 x 3 = |