MATHS 3

WALT – identify that repeated addition can be used as multiplication

X

- What is this sign called?
- Does it have any other names?
- How do we use it?

X

- What is this sign called? - multiplication
- Does it have any other names? – times, multiply, lots of, groups of
- How do we use it? – it is repeated addition

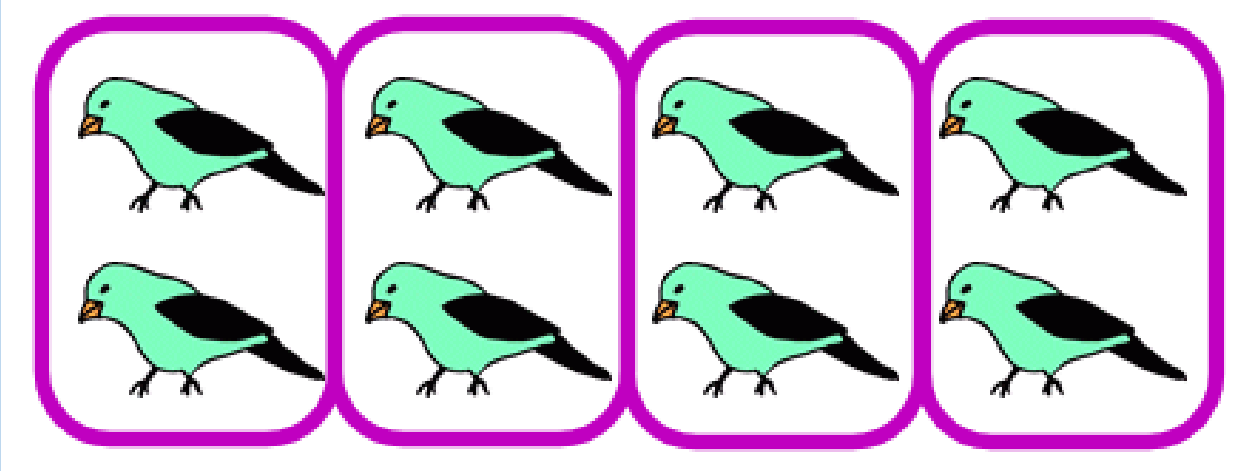

I have got **4** groups.
Each group has **2** birds.

$$2 + 2 + 2 + 2 = 8$$

Do you know the x number sentence?

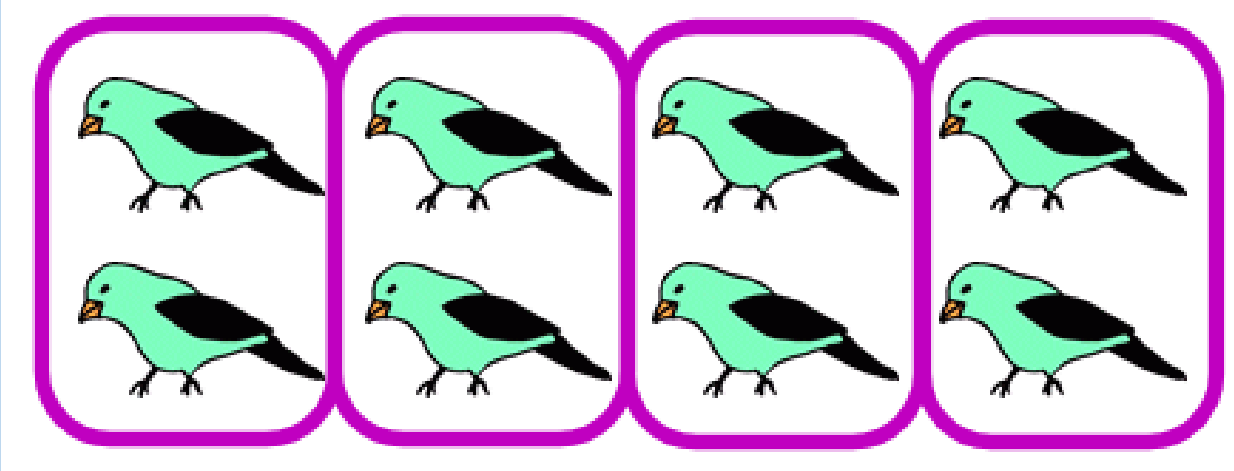

$$2 + 2 + 2 + 2 = 8$$

There are 4 lots of 2 so there are 8 altogether

There are $4 \times 2 = 8$

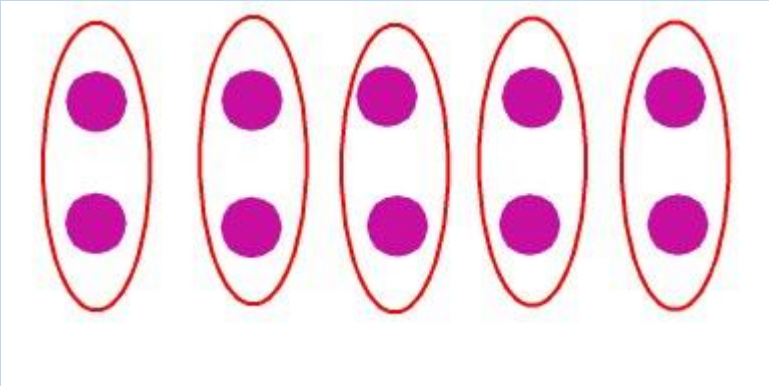

Repeated addition?

Multiplication sentence?

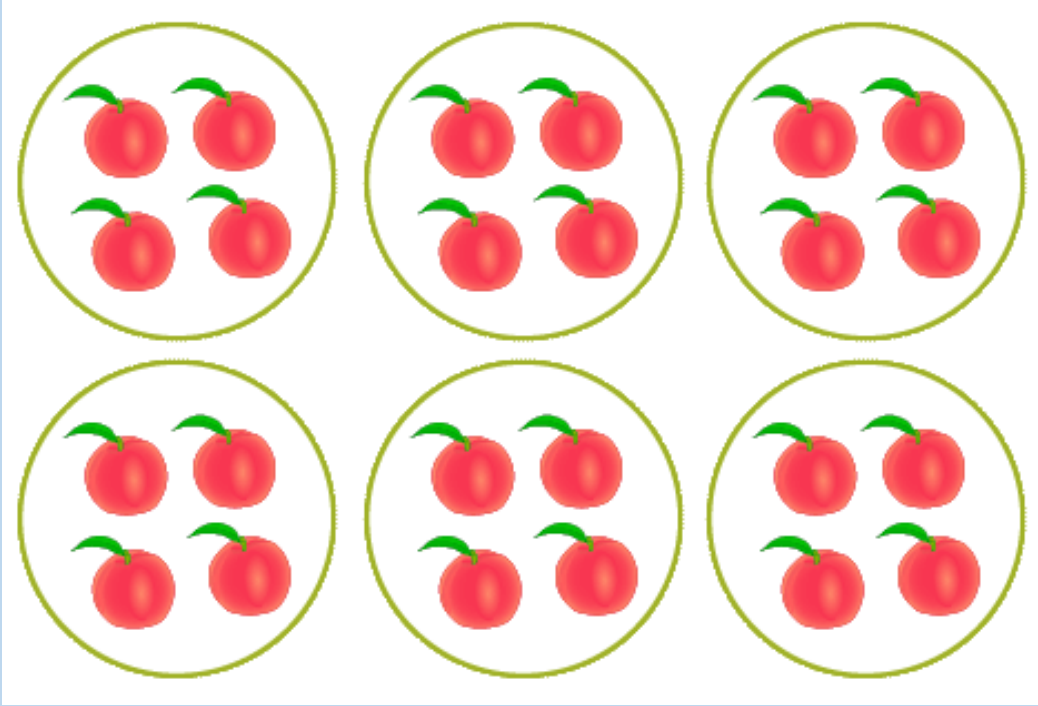

Repeated addition?

Multiplication sentence?

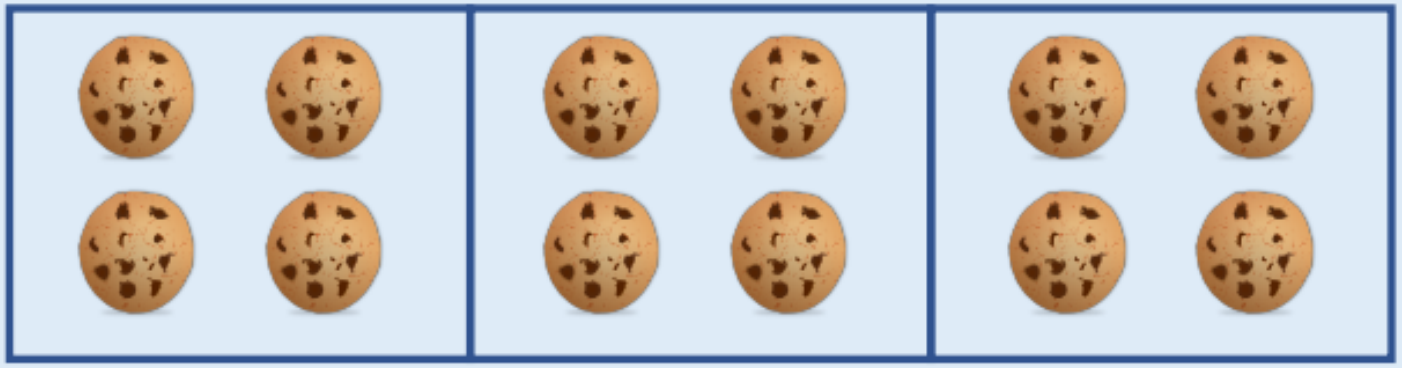

Try this one on your own

Complete the sentences to describe the equal groups.

Multiplication & Divis

$\square + \square + \square = 12$

$\square \times \square = 12$

There are _____ equal groups with _____ in each group.

There are three _____.

Addition	Multiplication
5 + 5 + 5	
	4 x 5
10 + 10 + 10 + 10	

Draw it	Repeated addition
	3 + 3 + 3
Multiplication	**Sentence**

Draw it	Repeated addition
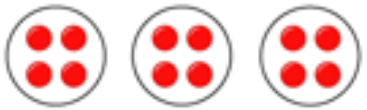	
Multiplication	**Sentence**

Draw it	Repeated addition
Multiplication	**Sentence**
2 x 5	

Draw it	Repeated addition
Multiplication	**Sentence**
	There are 5 lots of 3.